Name _____ Date _____

Solve. Write a multiplication equation for each problem.

Miguel swam 6 lengths of the pool. Po Lan swam 3 times as far as Miguel. Lionel swam $\frac{1}{3}$ as far as Miguel.

1. How many lengths did Po Lan swim? _____

Write the equation. _____

2. How many lengths did Lionel swim? _____

Write the equation. _____

Chris cut a length of rope that was 12 feet long. Dayna cut a rope 4 times as long as Chris's rope. Benita cut a rope $\frac{1}{4}$ as long as Chris's rope.

3. How long is Dayna's rope? _____

Write the equation. _____

4. How long is Benita's rope? _____

Write the equation. _____

Write two statements for each pair of treats. Use the word *times*.

Treat	Number
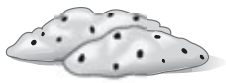	24
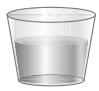	8
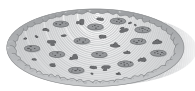	2

5. Compare cookies and drinks.

_____

_____

6. Compare drinks and pizzas.

_____

_____

7. Compare cookies and pizzas.

_____

_____

Solve.

8. $\frac{1}{3} \cdot 18 =$ _____

9. $\frac{1}{4}$ of $12 =$ _____

10. $\frac{1}{8} \cdot 32 =$ _____

11. $\frac{1}{9}$ of $27 =$ _____

12. $\frac{1}{8} \cdot 56 =$ _____

13. $\frac{1}{3}$ of $15 =$ _____

© Houghton Mifflin Harcourt Publishing Company

3-1 Name _____ Date _____

Remembering

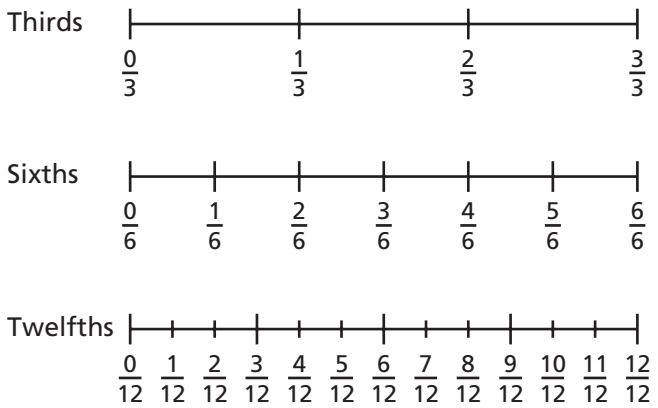

Use the number lines to complete Exercises 1–3.

1. If you run $\frac{2}{3}$ mile, how many sixths have you run?

_____

2. If you measure $\frac{5}{6}$ meter, how many twelfths have you measured?

_____

3. If you have $\frac{8}{12}$ of a pizza, how many thirds do you have?

_____

Write each fraction as a decimal.

4. $\frac{76}{1{,}000} =$ _____ **5.** $\frac{7}{10} =$ _____ **6.** $\frac{49}{100} =$ _____ **7.** $\frac{32}{1{,}000} =$ _____

Add or subtract.

8. $0.28 + 0.43 =$ _____ **9.** $0.7 + 0.04 =$ _____ **10.** $7.8 - 1.95 =$ _____

11. Stretch Your Thinking Draw a diagram that shows $\frac{1}{5}$ times 30 equals 6.

© Houghton Mifflin Harcourt Publishing Company

3-2 Homework

Name _____ Date _____

Multiply.

1. $\frac{2}{3} \cdot 15 =$ _____
2. $\frac{3}{4} \cdot 8 =$ _____
3. $\frac{7}{8} \cdot 32 =$ _____
4. $\frac{2}{9} \cdot 27 =$ _____
5. $\frac{3}{8} \cdot 56 =$ _____
6. $\frac{3}{4} \cdot 16 =$ _____
7. $\frac{2}{3} \cdot 21 =$ _____
8. $\frac{4}{5} \cdot 35 =$ _____
9. $\frac{5}{7} \cdot 28 =$ _____
10. $\frac{4}{9} \cdot 45 =$ _____
11. $\frac{5}{12} \cdot 24 =$ _____
12. $\frac{9}{10} \cdot 70 =$ _____
13. $\frac{7}{9} \cdot 18 =$ _____
14. $\frac{5}{8} \cdot 80 =$ _____
15. $\frac{4}{15} \cdot 45 =$ _____

Solve. *Show your work.*

16. Rebecca has 21 math problems to solve. She has solved $\frac{2}{7}$ of them. How many problems has she solved?

_____

17. Tessa shot 36 free throws. She made 27 of them. What fraction of her free throws did Tessa make?

_____

18. A carousel has 56 horses. $\frac{3}{8}$ of them are white. How many horses are not white?

_____

19. Nathan works at a hardware store. Today he sold 48 tools. $\frac{5}{6}$ of the tools he sold were hammers. How many hammers did Nathan sell today?

_____

© Houghton Mifflin Harcourt Publishing Company

Name _____ Date _____

Remembering

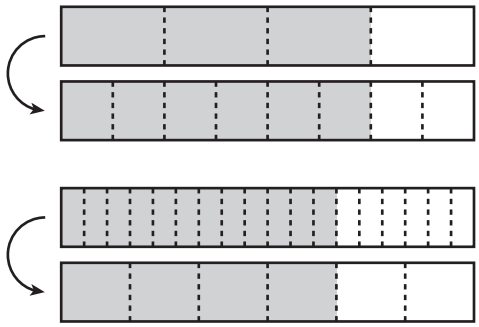

Complete each exercise about the pairs of fraction bars.

1. What equivalent fractions are shown? _____
2. Identify the multiplier. _____
3. What equivalent fractions are shown? _____
4. Identify the divisor. _____

Write each amount as a decimal number.

5. $\frac{84}{1,000}$ _____
6. $\frac{31564}{1,000}$ _____
7. $\frac{1176}{100}$ _____
8. $\frac{876}{1,000}$ _____

Solve. Write a multiplication equation for each problem.

Jonas has 8 sponsors for the school walk-a-thon.
Maura has 3 times as many sponsors as Jonas.
Trenton has $\frac{1}{4}$ as many sponsors as Jonas.

9. How many sponsors does Maura have? _____

   Write the equation. _____

10. How many sponsors does Trenton have? _____

    Write the equation. _____

11. **Stretch Your Thinking** Hannah and Jo are driving separately to a restaurant that is 60 miles away from their town. Hannah drives $\frac{3}{5}$ of the distance and Jo drives $\frac{5}{6}$ of the distance before stopping for gasoline. Who has driven farther? How many more miles does each driver need to drive to reach the restaurant?

_____

_____

_____

_____

© Houghton Mifflin Harcourt Publishing Company

3-3 **Name** **Date**

Homework

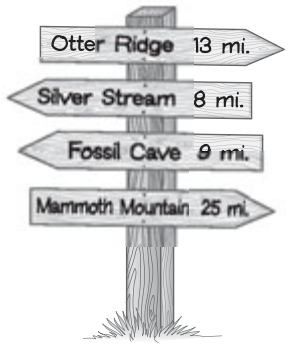

The campers in each cabin at Bear Claw Camp held a contest to see who could walk the farthest in one day. Use the sign to answer the questions. Write your answers as fractions.

1. The campers in Cabin A walked $\frac{1}{4}$ of the way to Otter Ridge. How many miles did they walk?

_____

2. The campers in Cabin B walked $\frac{2}{3}$ of the way to Silver Stream. How many miles did they walk?

_____

3. The campers in Cabin C walked $\frac{3}{5}$ of the way to Fossil Cave. How many miles did they walk?

_____

4. The campers in Cabin D walked $\frac{1}{6}$ of the way to Mammoth Mountain. How many miles did they walk?

_____

5. Which group of campers walked the farthest that day?

_____

6.

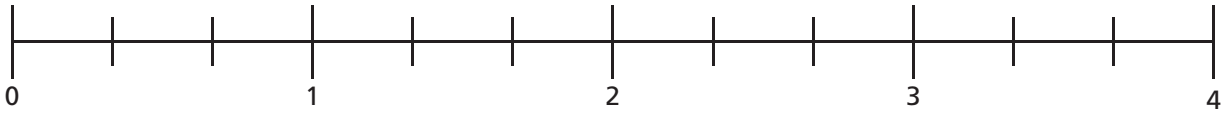

Show $\frac{2}{3}$ of 4 on the number line.

7. Write $\frac{2}{3}$ of 4 as a fraction. _____

8. Write $\frac{2}{3}$ of 4 as a mixed number. _____

Multiply. Write your answers as fractions.

9. $\frac{2}{7} \cdot 4 =$ _____ **10.** $\frac{2}{3} \cdot 8 =$ _____ **11.** $\frac{5}{6} \cdot 4 =$ _____

12. $\frac{2}{9} \cdot 20 =$ _____ **13.** $\frac{7}{9} \cdot 2 =$ _____ **14.** $\frac{3}{8} \cdot 5 =$ _____

15. $\frac{2}{3} \cdot 13 =$ _____ **16.** $\frac{5}{12} \cdot 18 =$ _____ **17.** $\frac{5}{9} \cdot 12 =$ _____

© Houghton Mifflin Harcourt Publishing Company

Name _____ Date _____

Remembering

Compare.

1. $\frac{5}{6}$ ◯ $\frac{5}{7}$
2. $\frac{1}{5}$ ◯ $\frac{1}{4}$
3. $\frac{8}{10}$ ◯ $\frac{6}{8}$
4. $\frac{6}{7}$ ◯ $\frac{7}{8}$
5. $\frac{2}{3}$ ◯ $\frac{3}{4}$
6. $\frac{8}{9}$ ◯ $\frac{6}{7}$

Compare.

7. 0.54 ◯ 0.65
8. 0.207 ◯ 0.342
9. 0.5 ◯ 0.47
10. 0.76 ◯ 0.67
11. 0.22 ◯ 0.41
12. 0.6 ◯ 0.06

Multiply.

13. $\frac{4}{5} \cdot 20 =$ _____
14. $\frac{2}{3} \cdot 21 =$ _____
15. $\frac{5}{8} \cdot 24 =$ _____
16. $\frac{1}{9} \cdot 36 =$ _____
17. $\frac{3}{4} \cdot 16 =$ _____
18. $\frac{2}{7} \cdot 14 =$ _____
19. $\frac{3}{12} \cdot 24 =$ _____
20. $\frac{8}{10} \cdot 80 =$ _____
21. $\frac{3}{9} \cdot 45 =$ _____

22. **Stretch Your Thinking** Write a multiplication equation using one whole number and one fraction that have a product of $\frac{18}{8}$.

_____

© Houghton Mifflin Harcourt Publishing Company

3-4

Homework

Name _____ Date _____

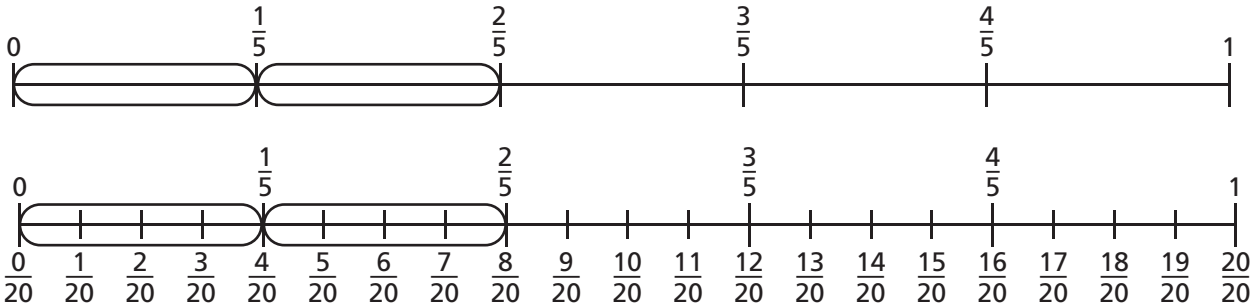

Tanith is using a number line to find $\frac{3}{4} \cdot \frac{2}{5}$. This is her work so far:

1. Explain Tanith's work so far to someone at home.

2. Finish Tanith's work by circling $\frac{3}{4}$ of each circled fifth. How many 20ths did you circle altogether? _____

What is $\frac{3}{4} \cdot \frac{2}{5}$? _____

3.

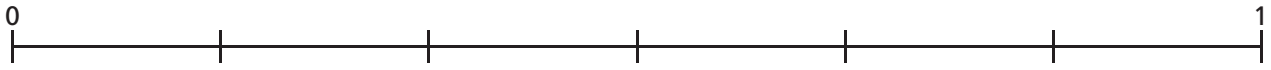

Use the number line to find $\frac{2}{3} \cdot \frac{5}{6}$. Label all the parts above and below. _____

Solve. *Show your work.*

4. Four friends at a party popped $\frac{3}{4}$ of a bag of popcorn. They ate half of what was popped. What fraction of the popcorn in the bag did they eat? _____

5. Ashley brought $\frac{7}{8}$ gallon of lemonade to the party. Her friends drank $\frac{2}{3}$ of it. How many gallons of lemonade did they drink? _____

Multiply. You do not need to simplify.

6. $\frac{2}{7} \cdot \frac{1}{3} =$ _____

7. $\frac{4}{9} \cdot \frac{2}{9} =$ _____

8. $\frac{1}{8} \cdot \frac{5}{6} =$ _____

9. $\frac{2}{7} \cdot 12 =$ _____

10. $\frac{4}{5} \cdot \frac{2}{3} =$ _____

11. $\frac{1}{7} \cdot \frac{3}{5} =$ _____

12. $\frac{9}{10} \cdot \frac{1}{2} =$ _____

13. $\frac{5}{12} \cdot 3 =$ _____

14. $\frac{5}{6} \cdot \frac{1}{6} =$ _____

© Houghton Mifflin Harcourt Publishing Company

Name _____ Date _____

Remembering

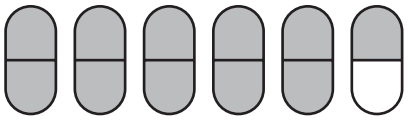

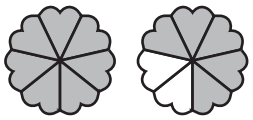

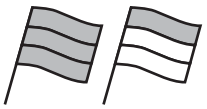

Name the mixed number shown by the shaded parts.

1. _____ **2.** _____ **3.** _____

Add.

4. 454 + 0.65 = _____ **5.** 80.55 + 0.91= _____ **6.** 31.78 m + 6.2 m = _____

7.

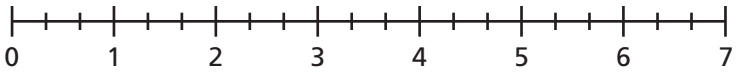

Show $\frac{1}{3}$ of 7 on the number line.

8. Write $\frac{1}{3}$ of 7 as a fraction. _____

9. Write $\frac{1}{3}$ of 7 as a mixed number. _____

10. Stretch Your Thinking Solve for the unknown fraction. Then divide and shade an area model to show the equation. $\frac{2}{5} \cdot ? = \frac{10}{30}$.

_____

© Houghton Mifflin Harcourt Publishing Company

3-5 Homework

Name _____ Date _____

Multiply. Simplify first if you can.

1. $\frac{2}{5} \cdot \frac{6}{7} =$ _____

2. $\frac{4}{9} \cdot \frac{1}{8} =$ _____

3. $\frac{5}{24} \cdot \frac{8}{15} =$ _____

4. $\frac{2}{17} \cdot \frac{8}{1} =$ _____

5. $\frac{3}{4} \cdot \frac{12}{25} =$ _____

6. $\frac{5}{7} \cdot \frac{3}{8} =$ _____

7. $\frac{3}{10} \cdot \frac{2}{3} =$ _____

8. $\frac{5}{16} \cdot \frac{2}{25} =$ _____

9. $\frac{4}{35} \cdot \frac{7}{12} =$ _____

10. $\frac{5}{6} \cdot \frac{7}{1} =$ _____

11. $\frac{7}{9} \cdot \frac{6}{49} =$ _____

12. $\frac{7}{8} \cdot \frac{2}{3} =$ _____

13. Which fraction is not equivalent to the others?

$\frac{3}{15}$ $\frac{2}{10}$ $\frac{1}{5}$ $\frac{9}{45}$ $\frac{10}{50}$ $\frac{6}{40}$ $\frac{7}{35}$ $\frac{100}{500}$

Solve. *Show your work*

14. In the town zoo, $\frac{3}{28}$ of the animals are birds. Of the birds, $\frac{4}{15}$ are birds of prey. What fraction of the animals at the zoo are birds of prey?

_____

15. Tuesday at the zoo, $\frac{5}{12}$ of the visitors were adults. Of these adults, $\frac{3}{10}$ were men. What fraction of the people who visited the zoo on Tuesday were men?

_____

16. On Tuesday, $\frac{14}{25}$ of the souvenirs purchased at the zoo gift shop were stuffed animals. Of the stuffed animals purchased, $\frac{10}{21}$ were bears. What fraction of the souvenirs purchased at the zoo gift shop on Tuesday were stuffed bears?

_____

© Houghton Mifflin Harcourt Publishing Company

Name _____ Date _____

Remembering

Add or subtract.

1. $1\frac{4}{5} + 5\frac{2}{5}$

2. $5\frac{1}{6} + 3\frac{5}{6}$

3. $1\frac{2}{3} - \frac{1}{3}$

4. $\frac{3}{4} + \frac{5}{4}$

5. $7\frac{8}{9} - 3\frac{5}{9}$

6. $6 - 4\frac{1}{2}$

Subtract.

7. 31,763 − 6.51 =

_____

8. 132.76 − 87.24 =

_____

9. 968.29 − 217.5 =

_____

10.

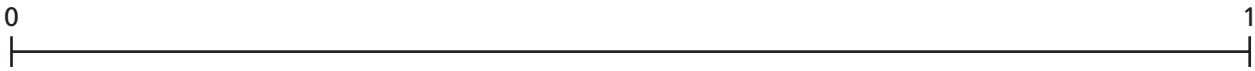

Use the number line to find $\frac{3}{4} \cdot \frac{2}{5}$. Label all the parts above and below.

$\frac{3}{4} \cdot \frac{2}{5} =$ _____

11. Stretch Your Thinking Write a word problem that will use the equation $\frac{2}{6} \cdot \frac{8}{10} = x$ in order to solve. Then simplify and multiply to solve.

_____

_____

_____

_____

© Houghton Mifflin Harcourt Publishing Company

3-6 Homework

Name _____ Date _____

Find each product by first rewriting each mixed number as a fraction.

1. $\frac{3}{7} \cdot 2\frac{1}{2} =$ _____

2. $1\frac{7}{10} \cdot 5 =$ _____

3. $2\frac{2}{3} \cdot 4\frac{1}{5} =$ _____

4. $5\frac{1}{3} \cdot \frac{3}{8} =$ _____

5. $\frac{5}{9} \cdot 1\frac{2}{5} =$ _____

6. $12 \cdot 2\frac{3}{4} =$ _____

7. $3\frac{1}{2} \cdot 3\frac{1}{2} =$ _____

8. $\frac{1}{9} \cdot 3\frac{9}{10} =$ _____

Solve. *Show your work.*

9. The bottom of Zeyda's jewelry box is a rectangle with length $5\frac{3}{8}$ inches and width $3\frac{1}{4}$ inches. What is the area of the bottom of the jewelry box?

_____

10. The Patel family went apple picking. The number of red apples they picked was $2\frac{2}{9}$ times the number of green apples they picked. If they picked 45 green apples, how many red apples did they pick?

_____

11. The art museum is $8\frac{1}{2}$ miles from Alison's house. Alison has ridden her bike $\frac{2}{3}$ of the way there so far. How far has she gone?

_____

© Houghton Mifflin Harcourt Publishing Company

Name _____ Date _____

Remembering

Add.

1. $\frac{3}{8} + \frac{1}{6}$

2. $\frac{1}{5} + \frac{3}{4}$

3. $\frac{5}{6} + \frac{1}{8}$

4. $\frac{1}{3} + \frac{2}{7}$

5. $\frac{2}{3} + \frac{1}{9}$

6. $\frac{4}{5} + \frac{1}{10}$

Use the Commutative Property to solve for *n*.

7. $55{,}207 + 87{,}331 = 87{,}331 + n$

$n =$ _____

8. $48.76 + 20.08 = 20.08 + n$

$n =$ _____

Multiply. Simplify first if you can.

9. $\frac{2}{3} \cdot \frac{3}{4} =$ _____

10. $\frac{7}{10} \cdot \frac{6}{7} =$ _____

11. $\frac{3}{5} \cdot \frac{5}{6} =$ _____

12. $\frac{5}{6} \cdot \frac{12}{25} =$ _____

13. $\frac{1}{2} \cdot \frac{4}{7} =$ _____

14. $\frac{2}{9} \cdot \frac{3}{8} =$ _____

15.

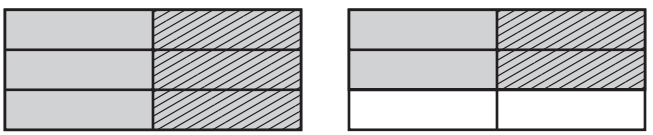

Stretch Your Thinking Complete the mixed number equation that is represented by the area model.

$\frac{1}{2} \cdot$ _____ $=$ _____

© Houghton Mifflin Harcourt Publishing Company

3-7 Homework

Name _____ Date _____

Solve.

1. $\frac{3}{4} \cdot \frac{1}{8}$
2. $\frac{2}{3} - \frac{1}{9}$
3. $\frac{1}{10} + \frac{1}{5}$
4. $\frac{2}{7} \cdot 12$
5. $\frac{1}{5} + \frac{2}{3}$
6. $\frac{1}{4} + \frac{3}{8}$
7. $\frac{5}{7} \cdot \frac{5}{6}$
8. $\frac{11}{12} + 3$
9. $\frac{4}{9} - \frac{2}{9}$
10. $\frac{1}{3} \cdot \frac{1}{8}$
11. $\frac{7}{8} \cdot \frac{3}{4}$
12. $10 - \frac{1}{9}$

Solve. *Show your work.*

13. Rodrigo's fish bowl holds $\frac{7}{8}$ gallon of water. It is now $\frac{1}{2}$ full. How much water is in it?

_____

14. Kenya jumped $7\frac{1}{6}$ feet. Janet jumped $6\frac{1}{3}$ feet. How much farther did Kenya jump?

_____

15. A group of hikers walked $8\frac{7}{10}$ miles to Caribou Cave and then $5\frac{1}{5}$ miles to Silver Stream. How far did they walk altogether?

_____

16. A recipe calls for $\frac{3}{4}$ cup of flour. Estevan wants to make $\frac{1}{3}$ of the recipe. How much flour will he need?

_____

17. A truck was carrying $2\frac{1}{8}$ tons of sand. When it arrived, only $1\frac{1}{2}$ tons of sand were left. How much sand was lost along the way?

_____

© Houghton Mifflin Harcourt Publishing Company

Name _____ Date _____

Remembering

Subtract.

1. $\frac{3}{4} - \frac{1}{6}$

2. $\frac{2}{9} - \frac{1}{10}$

3. $\frac{7}{8} - \frac{1}{4}$

4. $\frac{6}{7} - \frac{1}{3}$

5. $\frac{4}{5} - \frac{2}{3}$

6. $\frac{1}{2} - \frac{1}{8}$

Estimate each sum or difference.

7. $6.759 + 2.099$ _____

8. $\$44.25 - \$21.76$ _____

9. $14.6 + 2.4$ _____

Find each product by first rewriting each mixed number as a fraction.

10. $\frac{5}{8} \cdot 3\frac{1}{3} =$ _____

11. $4\frac{3}{5} \cdot 5 =$ _____

12. $1\frac{2}{5} \cdot 3\frac{4}{9} =$ _____

13. $6\frac{1}{5} \cdot \frac{5}{8} =$ _____

14. Stretch Your Thinking Give an example that shows how to use the Distributive Property to multiply a number by a sum. All of the numbers you use should be mixed numbers or fractions.

_____

_____

© Houghton Mifflin Harcourt Publishing Company

3-8 Name _____ Date _____

Homework

Complete each fraction box.

1.

$\frac{7}{8}$ and $\frac{3}{4}$	
>	$\frac{7}{8} > \frac{3}{4}$ or $\frac{7}{8} > \frac{6}{8}$
+	
−	
·	

2.

$\frac{1}{2}$ and $\frac{3}{5}$	
>	
+	
−	
·	

Solve. *Show your work.*

3. The Eagle Trucking Company must deliver $\frac{7}{8}$ ton of cement blocks and $\frac{5}{8}$ ton of bricks to one place. How much will this load weigh?

_____

4. A truck carried $3\frac{1}{3}$ tons of sand, but lost $\frac{1}{4}$ ton along the way. How many tons of sand were delivered?

_____

5. The trucking company also needs to deliver $1\frac{2}{3}$ tons of oak logs and $1\frac{7}{12}$ tons of maple logs. Which load weighs more?

_____

6. In a load of $\frac{3}{4}$ ton of steel rods, $\frac{1}{8}$ of them are bent. How many tons of steel rods are bent?

_____

7. The company delivered $1\frac{3}{5}$ tons of bricks to one building site. They delivered $2\frac{1}{2}$ times this much to a second site. What was the weight of the load the company delivered to the second site?

_____

© Houghton Mifflin Harcourt Publishing Company

Name _____ Date _____

Remembering

Multiply.

1. $\begin{array}{r} 2{,}548 \\ \times \quad 5 \\ \hline \end{array}$

2. $\begin{array}{r} 21 \\ \times\ 45 \\ \hline \end{array}$

3. $\begin{array}{r} 3{,}015 \\ \times \quad 6 \\ \hline \end{array}$

4. $\begin{array}{r} 33 \\ \times\ 4 \\ \hline \end{array}$

5. $\begin{array}{r} 65 \\ \times\ 87 \\ \hline \end{array}$

6. $\begin{array}{r} 215 \\ \times\ 9 \\ \hline \end{array}$

Find each product by first rewriting each mixed number as a fraction.

7. $4\frac{4}{9} \cdot 2\frac{2}{3} =$ _____

8. $6\frac{1}{5} \cdot 10 =$ _____

9. $3\frac{5}{6} \cdot \frac{12}{13} =$ _____

10. $5\frac{1}{3} \cdot \frac{3}{5} =$ _____

Solve.

11. $\frac{6}{7} - \frac{2}{7}$

12. $\frac{4}{9} + \frac{2}{3}$

13. $\frac{2}{3} \cdot \frac{9}{10}$

14. $\frac{3}{5} \cdot \frac{5}{8}$

15. $8 - \frac{1}{7}$

16. $\frac{1}{6} + \frac{3}{8}$

17. Stretch Your Thinking Write and solve a word problem that requires multiplying two mixed numbers.

_____

_____

_____

_____

_____

© Houghton Mifflin Harcourt Publishing Company

Name _____ Date _____

Predict whether the product will be greater than, less than, or equal to the second factor. Then compute the product.

1. $\frac{4}{5} \cdot 6 = x$

Predict: x ◯ 6

Compute: $x =$ _____

2. $1\frac{1}{9} \cdot 6 = x$

Predict: x ◯ 6

Compute: $x =$ _____

3. $\frac{10}{10} \cdot 6 = x$

Predict: x ◯ 6

Compute: $x =$ _____

4. $\frac{2}{2} \cdot \frac{5}{6} = x$

Predict: x ◯ $\frac{5}{6}$

Compute: $x =$ _____

5. $\frac{5}{6} \cdot \frac{5}{6} = x$

Predict: x ◯ $\frac{5}{6}$

Compute: $x =$ _____

6. $1\frac{1}{3} \cdot \frac{5}{6} = x$

Predict: x ◯ $\frac{5}{6}$

Compute: $x =$ _____

Solve. *Show your work.*

7. James is $1\frac{3}{7}$ times as tall as his brother. His brother is $3\frac{1}{2}$ feet tall.

Is James's height more or less than $3\frac{1}{2}$ feet?

_____

How tall is James?

_____

8. South Middle School has 750 students. North Middle School has $\frac{13}{15}$ times as many students as South.

Does North Middle School have more or fewer than 750 students?

_____

How many students attend North Middle School?

_____

© Houghton Mifflin Harcourt Publishing Company

Name _____ Date _____

Remembering

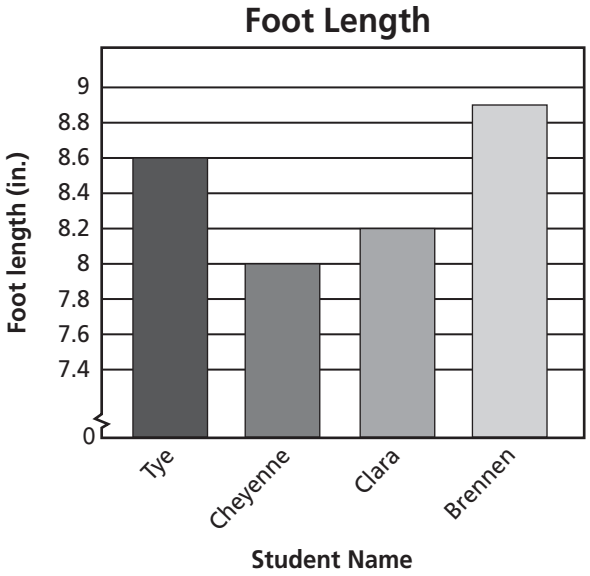

Perry measured the foot length of four friends for a science fair experiment. Then, he made a bar graph to display his results.

1. How much longer is Brennen's foot than Clara's foot?

_____

2. What is the difference between the longest foot and the shortest foot?

_____

Solve.

3. $\frac{7}{8} \cdot \frac{4}{9}$

4. $11 - \frac{3}{4}$

5. $\frac{4}{5} + \frac{7}{10}$

6. $\frac{9}{12} - \frac{5}{12}$

7. $\frac{7}{15} + \frac{2}{3}$

8. $\frac{5}{6} \cdot \frac{9}{11}$

Complete each fraction box.

$\frac{7}{12}$ and $\frac{5}{6}$	
>	
+	
−	
·	

$\frac{4}{5}$ and $\frac{2}{3}$	
>	
+	
−	
·	

9. **Stretch Your Thinking** Write two multiplication equations using fractions and mixed numbers. Write one equation that will have a product greater than the first factor. Then write another equation that will have a product less than the first factor.

_____

© Houghton Mifflin Harcourt Publishing Company

3-10

Homework

Name _____ Date _____

Divide

1. $5 \div 6 =$ _____

2. $9 \div \frac{1}{5} =$ _____

3. $33 \div 30 =$ _____

4. $8 \div \frac{1}{6} =$ _____

5. $3 \div 10 =$ _____

6. $4 \div \frac{1}{9} =$ _____

7. $100 \div \frac{1}{6} =$ _____

8. $1 \div 100 =$ _____

9. $\frac{1}{5} \div 8 =$ _____

10. $\frac{1}{8} \div 7 =$ _____

11. $\frac{1}{2} \div 9 =$ _____

12. $\frac{1}{3} \div 5 =$ _____

Solve. *Show your work.*

13. Alexander is dividing oranges into eighths. He has 5 oranges. How many eighths will he have?

_____

14. Carrie has 32 ounces of ice cream to divide equally among 10 people. How much ice cream will each person get?

_____

15. Nayati wants to swim 50 miles this school year. She plans to swim $\frac{1}{4}$ mile each day. How many days will it take her to swim 50 miles?

_____

16. Eric has $\frac{1}{3}$ of a watermelon to share equally with 3 friends. How much will each person get?

_____

17. A gardener needs to pack 16 pounds of beans into 20 bags. He wants all the bags to weigh about the same. About how much will each bag weigh?

_____

© Houghton Mifflin Harcourt Publishing Company

Remembering

Add or subtract.

1. $2\frac{3}{4} - 1\frac{5}{8}$

2. $4\frac{2}{3} + 1\frac{5}{9}$

3. $10\frac{1}{2} - 3\frac{4}{5}$

4. $7 - 2\frac{1}{6}$

5. $3\frac{2}{5} + 4\frac{5}{6}$

6. $8\frac{1}{3} + 1\frac{3}{4}$

Complete each fraction box.

7.

$\frac{2}{5}$ and $\frac{2}{7}$	
>	
+	
−	
·	

8.

$\frac{5}{6}$ and $\frac{6}{7}$	
>	
+	
−	
·	

Predict whether the product will be greater than, less than, or equal to the second factor. Then compute the product.

9. $\frac{2}{3} \cdot 5 = x$

Predict: x ◯ 5

Compute: $x =$ _____

10. $\frac{3}{3} \cdot 5 = x$

Predict: x ◯ 5

Compute: $x =$ _____

11. $1\frac{1}{6} \cdot 5 = x$

Predict: x ◯ 5

Compute: $x =$ _____

12. **Stretch Your Thinking** Draw a diagram to show how many twelfths there are in 3. Describe a situation in which you would need to know how many twelfths there are in 3.

_____

_____

_____

© Houghton Mifflin Harcourt Publishing Company

3-11

Homework

Name _____ Date _____

1. Consider the division problem $\frac{1}{2} \div 3$.

Describe a situation this division could represent.

_____

_____

Draw a diagram to represent the division. Then find the solution.

Write an equation. Then solve. *Show your work.*

2. A rectangle has an area of 12 square feet and a length of 5 feet. What is its width?

_____

3. A tortoise must walk $\frac{1}{12}$ mile to visit a friend. He plans to break the journey into four equal parts with breaks in between. How long will each part of his journey be?

_____

4. Harry worked 7 hours last week. This is $\frac{1}{3}$ as many hours as Aidan worked. How many hours did Aidan work?

_____

5. Lin is a camp counselor. She is making small bags of trail mix for campers to take on a hike. She has 2 pounds of raisins and is putting $\frac{1}{8}$ pound in each bag. How many bags can she fill before she runs out of raisins?

_____

6. Mr. Ramirez bought $\frac{1}{4}$ pounds of cashews. He divided the cashews equally among his three children. How much did each child get?

_____

© Houghton Mifflin Harcourt Publishing Company

Remembering

Add or subtract.

1. $1\frac{1}{8} + 4\frac{2}{3}$

2. $6\frac{1}{4} - 4\frac{5}{6}$

3. $9\frac{1}{3} + 7\frac{8}{9}$

4. $5\frac{2}{7} + 5\frac{11}{14}$

5. $4 - 2\frac{2}{5}$

6. $6\frac{5}{8} + 3\frac{1}{2}$

Predict whether the product will be greater than, less than, or equal to the second factor. Then compute the product.

7. $\frac{5}{5} \cdot 9 = x$
   Predict: x ◯ 9
   Compute: $x =$ _____

8. $\frac{7}{8} \cdot 9 = x$
   Predict: x ◯ 9
   Compute: $x =$ _____

9. $1\frac{3}{5} \cdot 9 = x$
   Predict: x ◯ 9
   Compute: $x =$ _____

10. $1\frac{1}{2} \cdot \frac{4}{5} = x$
    Predict: x ◯ $\frac{4}{5}$
    Compute: $x =$ _____

11. $\frac{6}{6} \cdot \frac{4}{5} = x$
    Predict: x ◯ $\frac{4}{5}$
    Compute: $x =$ _____

12. $\frac{2}{5} \cdot \frac{4}{5} = x$
    Predict: x ◯ $\frac{4}{5}$
    Compute: $x =$ _____

Divide.

13. $6 \div \frac{1}{4} =$ _____

14. $2 \div 3 =$ _____

15. $10 \div 3 =$ _____

16. $200 \div \frac{1}{4} =$ _____

17. $\frac{1}{4} \div 8 =$ _____

18. $\frac{1}{7} \div 6 =$ _____

19. **Stretch Your Thinking** Harrison is playing a board game that has a path of 100 spaces. After his first turn, he is $\frac{1}{5}$ of the way along the spaces. On his second turn, he moves $\frac{1}{4}$ fewer spaces than he moved on his first turn. On his third turn, he moves $1\frac{1}{4}$ times as many spaces than he moved on his first turn. What space is he on after three turns?

_____

© Houghton Mifflin Harcourt Publishing Company

3-12

Homework

Name _____ Date _____

Solve.

1. $5 \cdot \frac{1}{3} =$ _____

2. $5 \div \frac{1}{3} =$ _____

3. $\frac{1}{8} \div 2 =$ _____

4. $27 \div 10 =$ _____

5. $5 \div \frac{1}{100} =$ _____

6. $12 \cdot \frac{1}{9} =$ _____

7. $\frac{3}{5} \cdot \frac{10}{27} =$ _____

8. $16 \div \frac{1}{4} =$ _____

9. $\frac{1}{5} \div 10 =$ _____

10. $10 \div \frac{1}{5} =$ _____

11. $\frac{1}{8} \cdot 14 =$ _____

12. $18 \div 20 =$ _____

Tell whether you need to multiply or divide. Then solve. *Show your work.*

13. A dime weighs about $\frac{1}{12}$ ounce. Jody has 1 pound (16 ounces) of dimes. About many dimes does she have?

_____

14. Maddie has 180 coins. Of these coins, $\frac{1}{12}$ are dimes. About how many dimes does she have?

_____

15. A rectangle has length 3 feet and width $\frac{1}{4}$ foot. What is the area of the rectangle?

_____

16. A rectangle has area 3 square feet and width $\frac{1}{2}$ foot. What is the length of the rectangle?

_____

17. Nisha wants to study 5 hours for the spelling bee. If she studies $\frac{1}{3}$ hour per night, how many nights will she have to study?

_____

© Houghton Mifflin Harcourt Publishing Company

3-12 Name _____ Date _____

Remembering

Multiply.

1. $134 \cdot 5 =$ _____ **2.** $44 \cdot 21 =$ _____ **3.** $7 \cdot 57 =$ _____

4. $4{,}507 \cdot 3 =$ _____ **5.** $36 \cdot 76 =$ _____ **6.** $1{,}928 \cdot 6 =$ _____

Divide.

7. $\frac{1}{9} \div 2 =$ _____ **8.** $100 \div \frac{1}{3} =$ _____ **9.** $\frac{1}{5} \div 4 =$ _____

10. $4 \div 5 =$ _____ **11.** $12 \div 5 =$ _____ **12.** $8 \div \frac{1}{7} =$ _____

Write an equation. Then solve. *Show your work.*

13. Marc is running 5 kilometers at track practice. He decides to break the run into 3 equal lengths. How long will each length be?

_____

14. **Stretch Your Thinking** Using a whole number and a fraction as factors, write a multiplication equation with a product less than the whole number factor. Draw a picture to show how the product is less than the whole number factor.

_____

© Houghton Mifflin Harcourt Publishing Company

3-13

Homework

Name _____ Date _____

Solve. *Show your work.*

1. Dan's Ice Cream comes in cartons of two sizes. The large carton holds $4\frac{1}{2}$ pounds. The small carton holds $1\frac{3}{4}$ pounds less. How much ice cream does the small carton hold?

_____

2. Mac picked four baskets of blueberries. The weights of the berries in pounds are given below. Order the weights from lightest to heaviest.

$\frac{5}{4}$ $\frac{9}{10}$ $\frac{4}{5}$ $\frac{13}{20}$

_____

3. Four cones of Dan's Ice Cream hold $\frac{1}{2}$ pound. How much ice cream does each cone hold?

_____

4. If a dish of ice cream holds $\frac{1}{4}$ pound, how many dishes can you get from a $4\frac{1}{2}$-pound carton of Dan's Ice Cream?

_____

Solve. Give your answer in simplest form.

5. $3 \div \frac{1}{5} =$ _____

6. $1\frac{3}{4} + \frac{11}{16} =$ _____

7. $\frac{9}{14} \cdot 2\frac{1}{3} =$ _____

8. $2\frac{3}{5} \cdot 6 =$ _____

9. $\frac{1}{3} + \frac{3}{5} =$ _____

10. $\frac{5}{6} + \frac{8}{9} =$ _____

11. $\frac{1}{8} \div 4 =$ _____

12. $\frac{2}{5} - \frac{1}{10} =$ _____

13. $3\frac{5}{7} - 1\frac{1}{2} =$ _____

14. $\frac{7}{8} \cdot \frac{2}{7} =$ _____

© Houghton Mifflin Harcourt Publishing Company

3-13 Name _____ Date _____

Remembering

Use benchmarks of 0, $\frac{1}{2}$, and 1 to estimate the sum or difference. Then find the actual sum or difference.

1. $\frac{5}{10} + \frac{4}{9}$

Estimate: _____

Sum: _____

2. $\frac{13}{14} - \frac{3}{7}$

Estimate: _____

Difference: _____

3. $\frac{8}{9} - \frac{7}{8}$

Estimate: _____

Difference: _____

4. $\frac{13}{14} + \frac{3}{4}$

Estimate: _____

Sum: _____

Write an equation. Then solve. *Show your work.*

5. A rectangle has an area of 20 square feet and a length of 6 feet. What is its width?

_____

6. Bailey attends gymnastics practice for 8 hours each week. This is $\frac{1}{4}$ the number of hours that the gym is open for practice. How many hours is the gym open for practice?

_____

Solve.

7. $\frac{1}{4} \div 3 =$ _____

8. $\frac{1}{4} \cdot 3 =$ _____

9. $14 \cdot \frac{1}{6} =$ _____

10. Stretch Your Thinking How is solving $\frac{1}{8} \div 5$ different from solving $\frac{1}{8} \cdot 5$?

_____

_____

_____

_____

_____

© Houghton Mifflin Harcourt Publishing Company

Name _____ Date _____

These graphs show the instruments in two different high school marching bands.

Carter School Marching Band

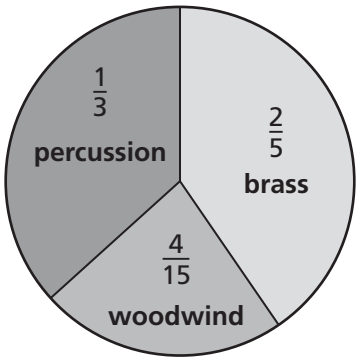

Reagan School Marching Band

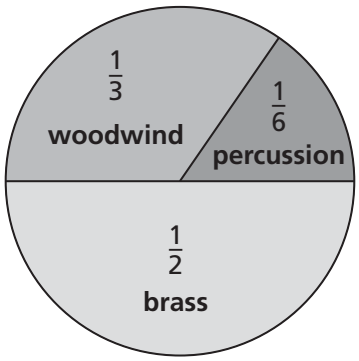

Solve. Use the circle graphs. *Show your work.*

1. The Reagan School Marching Band has three percussion musicians. How many musicians altogether are in the band?

_____

2. There are 30 musicians in the Carter School Marching Band. How many of them play brass instruments?

_____

Suppose both bands decide to combine and perform as one band.

3. What fraction of the band members will play a brass instrument?

_____

4. What fraction of the band members will play a percussion instrument?

_____

5. What fraction of the band members will play a woodwind instrument?

_____

© Houghton Mifflin Harcourt Publishing Company

Name _____ Date _____

Remembering

Solve. Explain how you know your answer is reasonable. *Show your work.*

1. James's garden has a length of $12\frac{1}{4}$ feet and a width of $9\frac{2}{3}$ feet. What length of fencing will he need to surround his garden?

Answer: _____

Why is the answer reasonable?

_____

_____

Solve.

2. $\frac{1}{11} \div 3 =$ _____

3. $6 \div \frac{1}{3} =$ _____

4. $\frac{2}{3} \cdot \frac{5}{7} =$ _____

5. $\frac{1}{12} \div 5 =$ _____

6. $7 \cdot \frac{1}{8} =$ _____

7. $\frac{1}{5} \cdot 12 =$ _____

Solve. *Show your work.*

8. Kayla packs 4 boxes that weigh $\frac{1}{6}$ pound altogether. What does each box weigh?

_____

9. Mrs. Blackwell put $4\frac{2}{3}$ grams on the scale during a lab in science class. Then, she added $2\frac{5}{6}$ grams to the scale. How many grams are on the scale in all?

_____

10. **Stretch Your Thinking** If you start with 1 and repeatedly multiply by $\frac{1}{2}$, will you reach 0? Explain why or why not.

_____

_____

_____

_____

© Houghton Mifflin Harcourt Publishing Company